Addition cards

5 + 1 = 6	5 + 2 = 7
5 + 3 = 8	5 + 4 = 9
5 + 5 = 10	5 + 0 = 5

© Hamilton Trust

How many dogs?

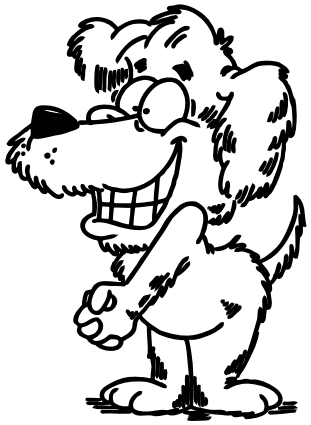

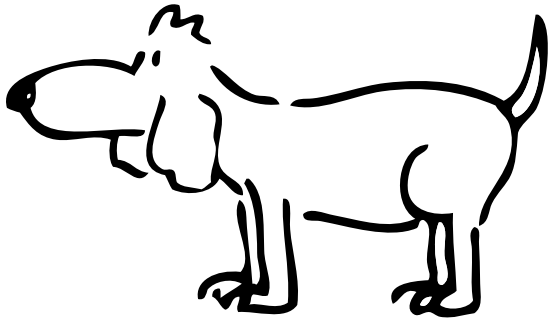

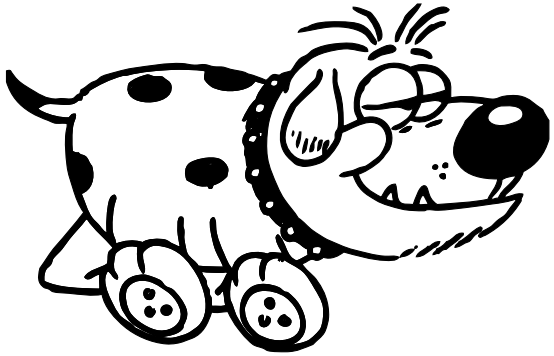

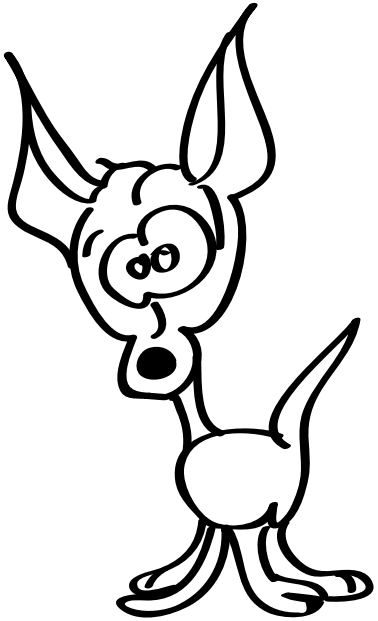

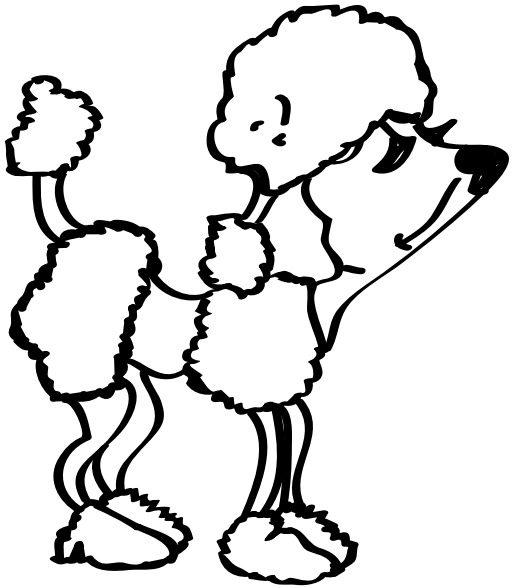

© Hamilton Trust

How many dogs?

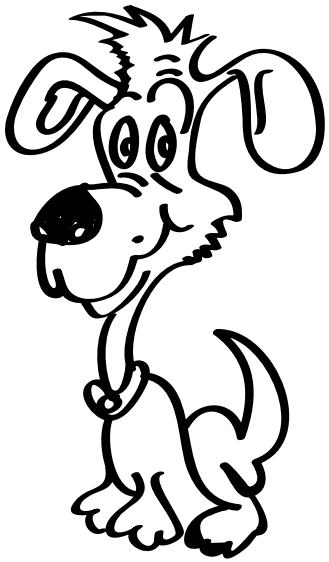

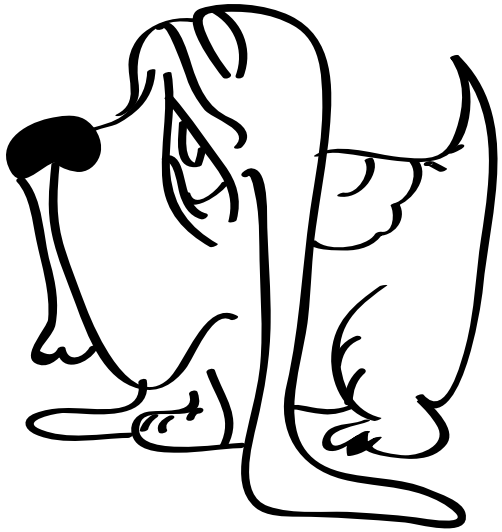

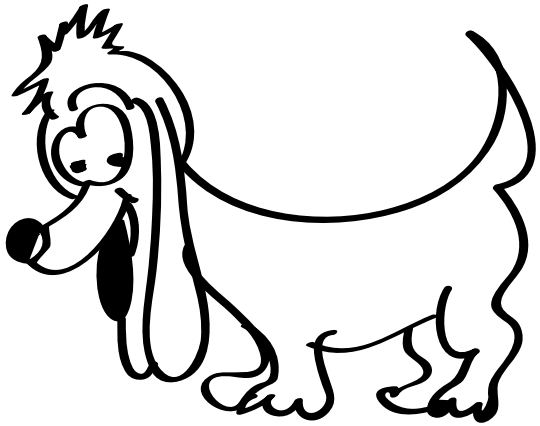

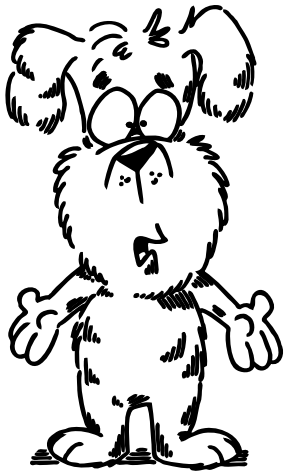

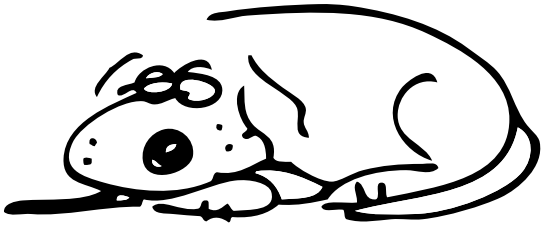

© Hamilton Trust