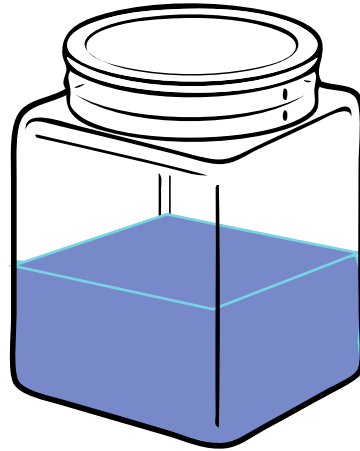
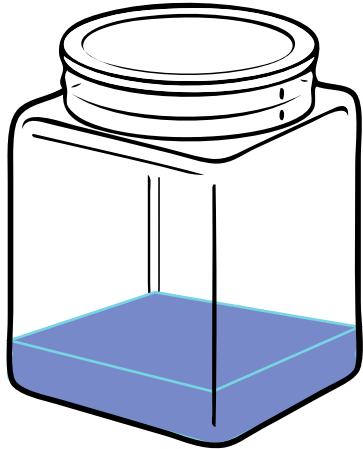





Empty and full



empty



nearly empty

half full

nearly full


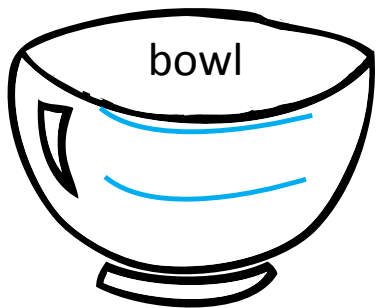
full

Comparing capacities



Draw a line from each container to show many cupfuls it holds.

Write the containers in order from the least capacity to the greatest capacity.



4 cupfuls

6 cupfuls

8 cupfuls

2 cupfuls